Name : _ Class : _

Division

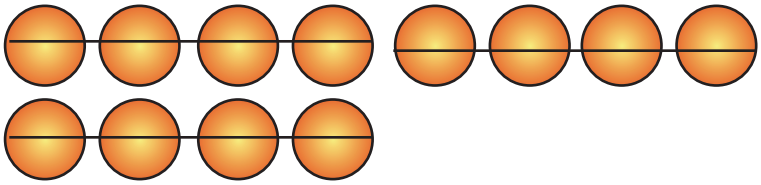

12 divided by 4 =

1.

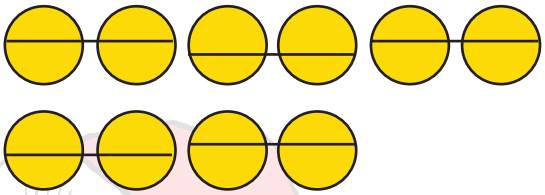

10 divided by 2 =

2.

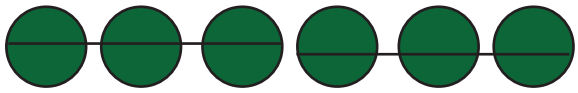

6 divided by 3 =

3.

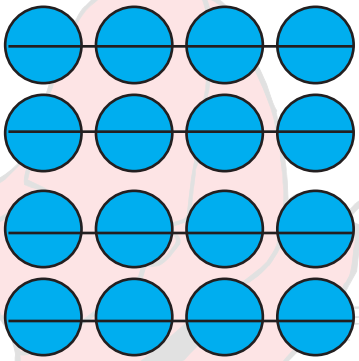

16 divided by 4 =

4.

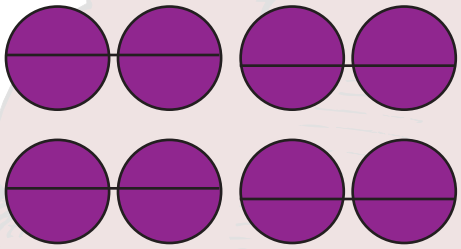

8 divided by 2 =

5.

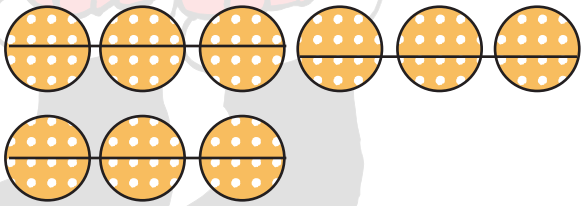

9 divided by 3 =

6.